3D shapes are shapes that are <u>not flat</u>.

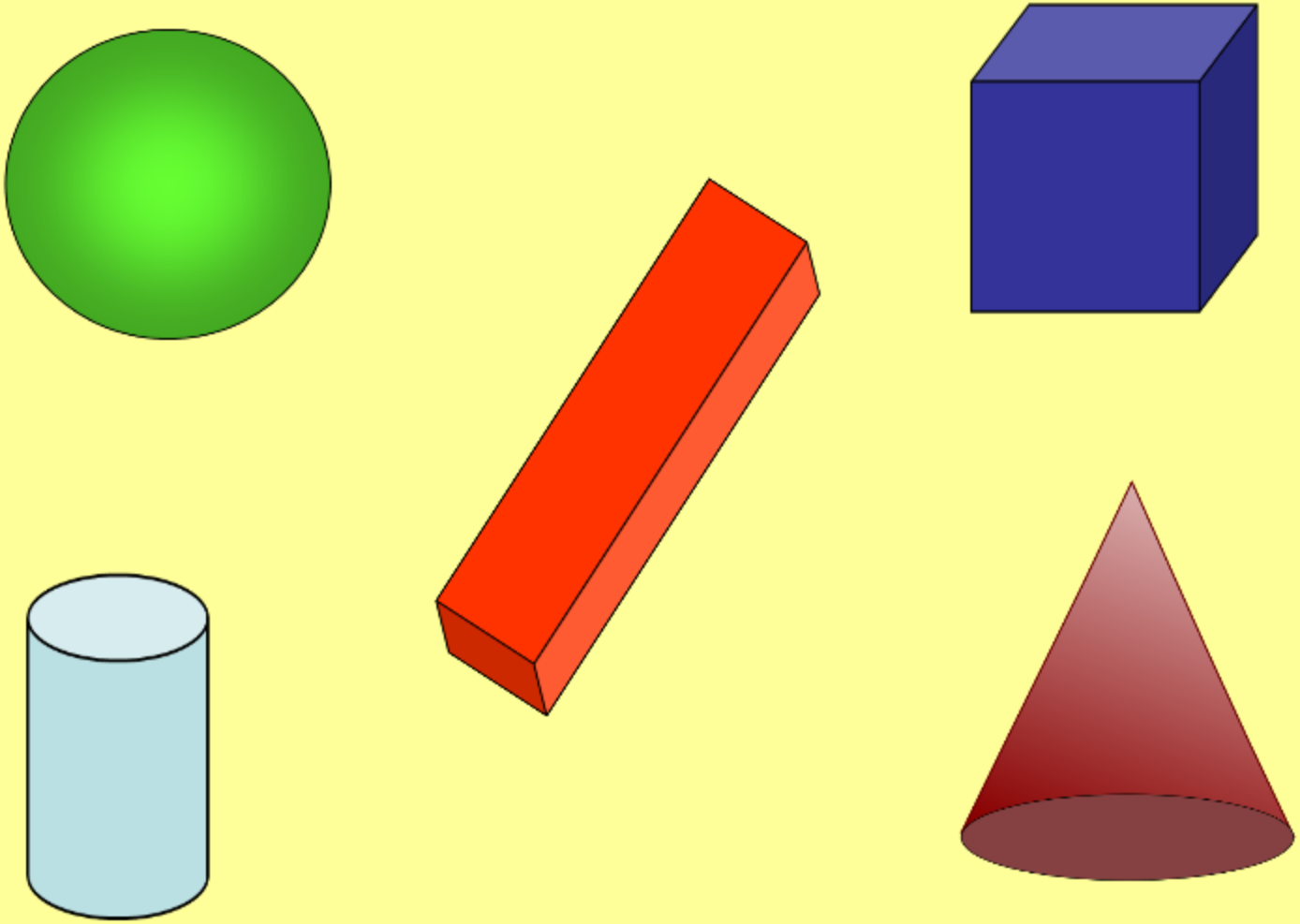

3D Shapes

3D shapes are fat, not flat.

A cone is like a party hat. 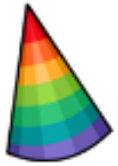

A sphere is like a bouncing ball. 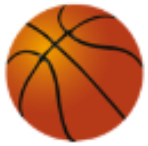

A cuboid is long and tall. 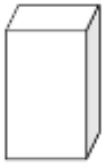

A cyclinder is a can of pop. 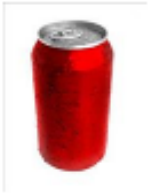

A cube is like a dice you drop. 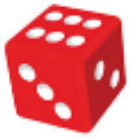

3D shapes are here and there,

3D shapes are everywhere!

sphere

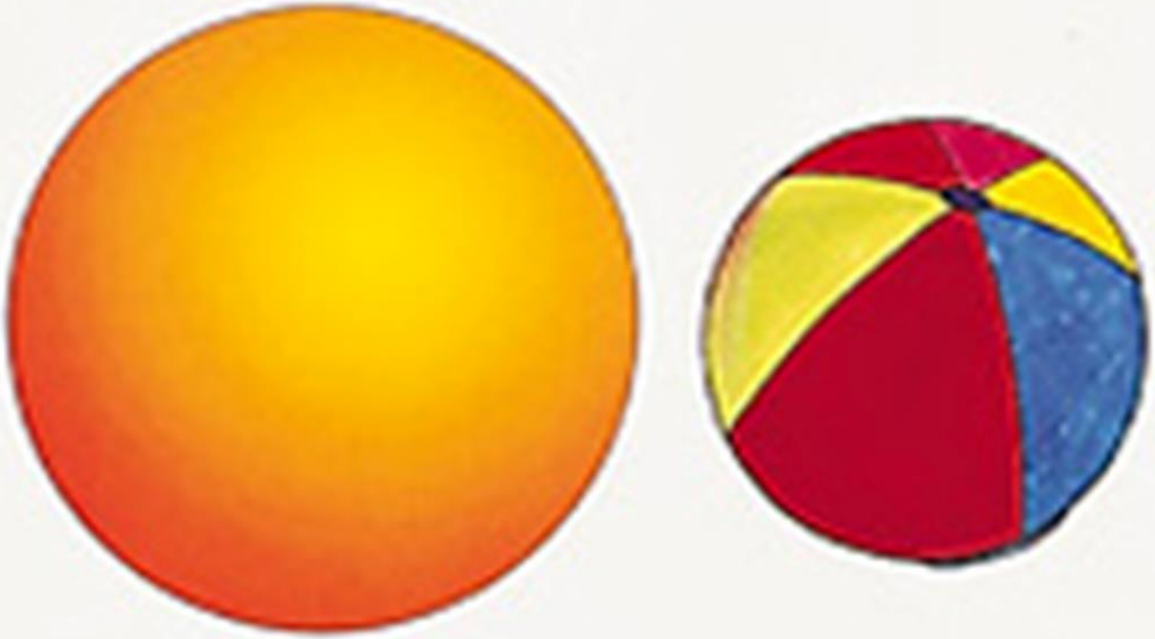

cube

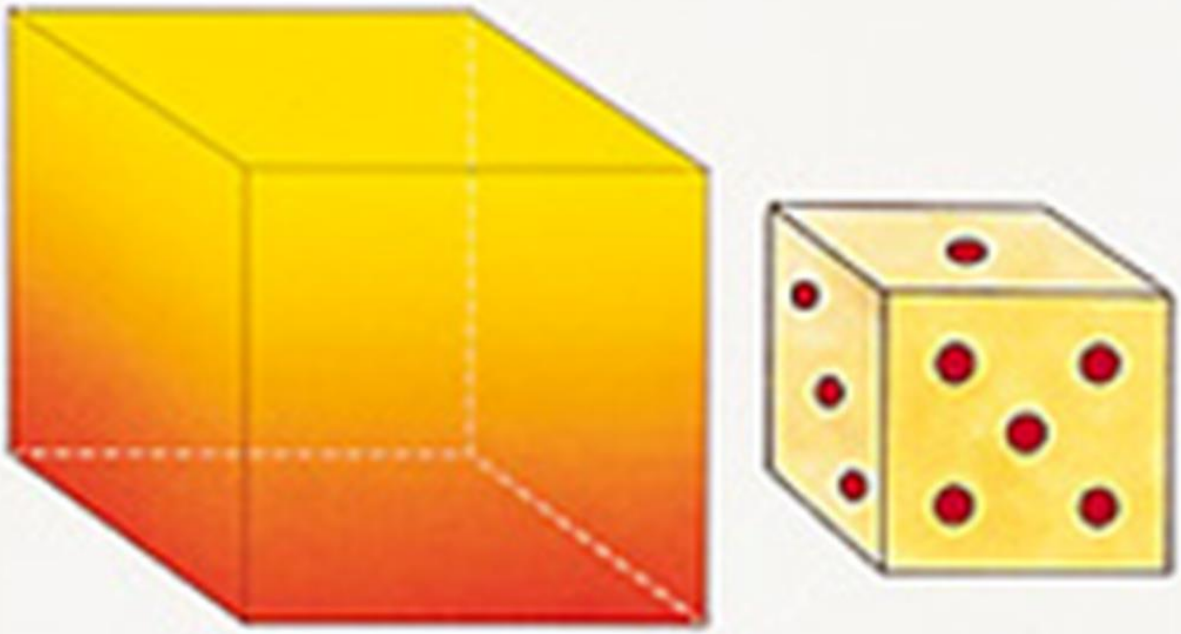

cuboid

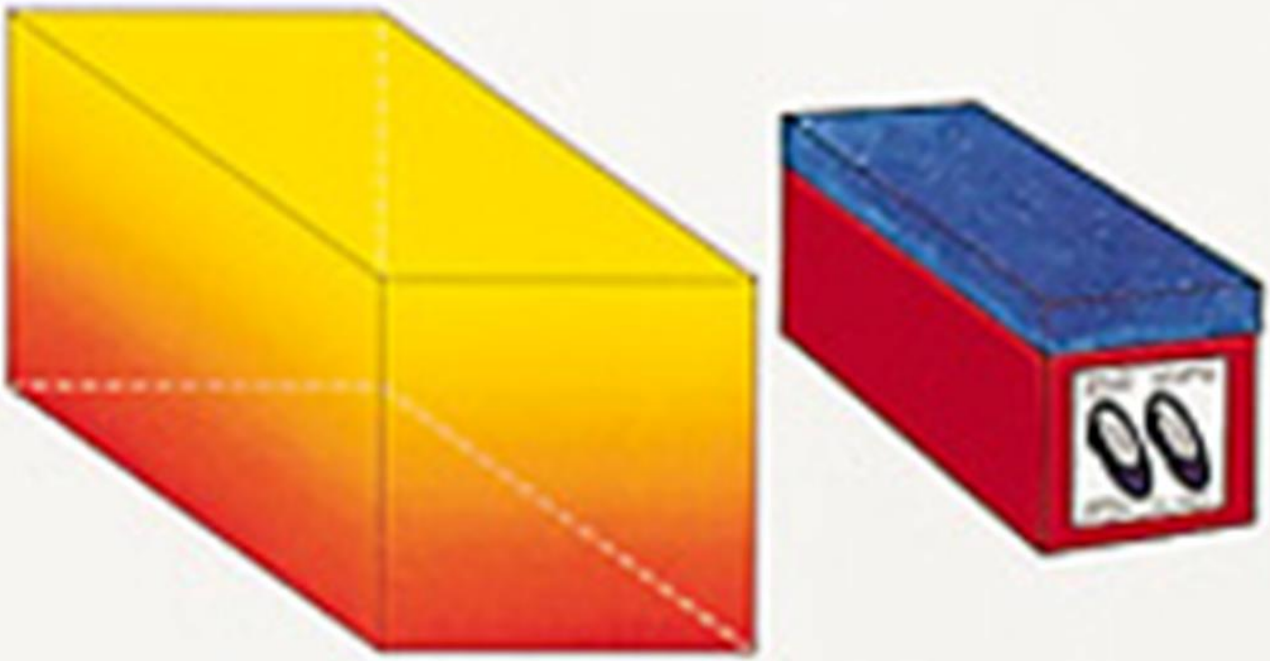

cylinder

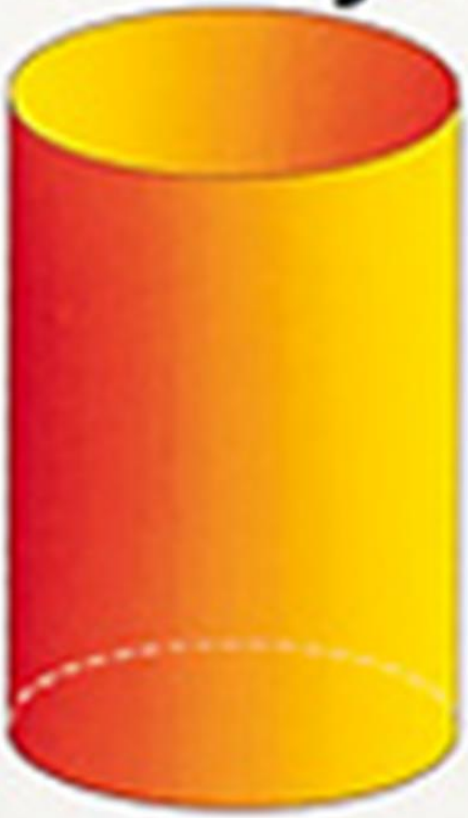

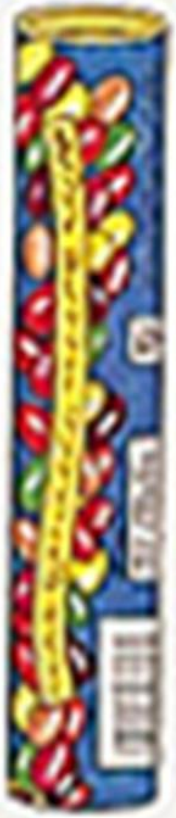

cone

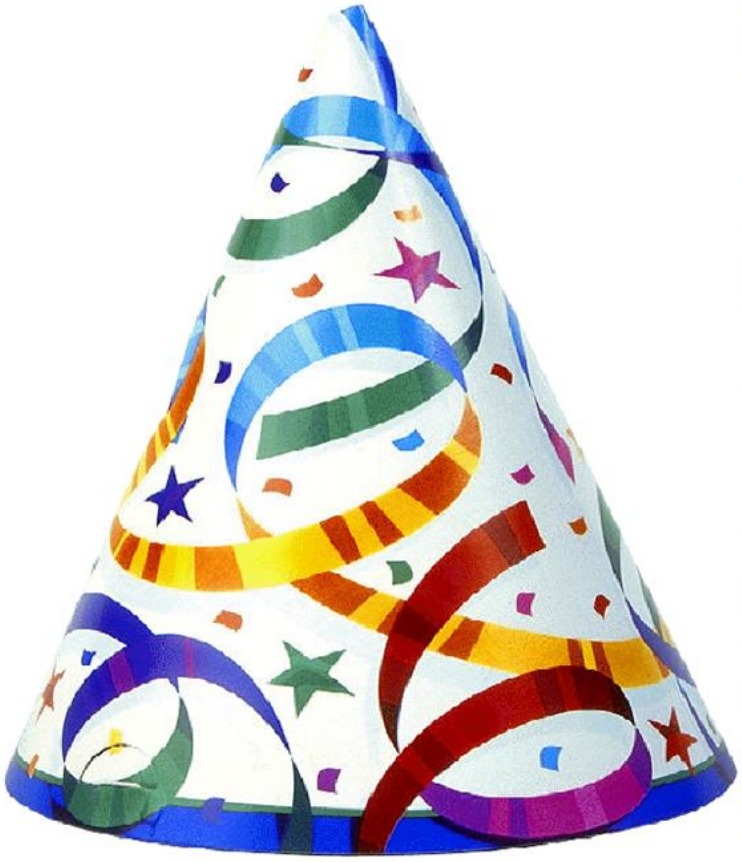

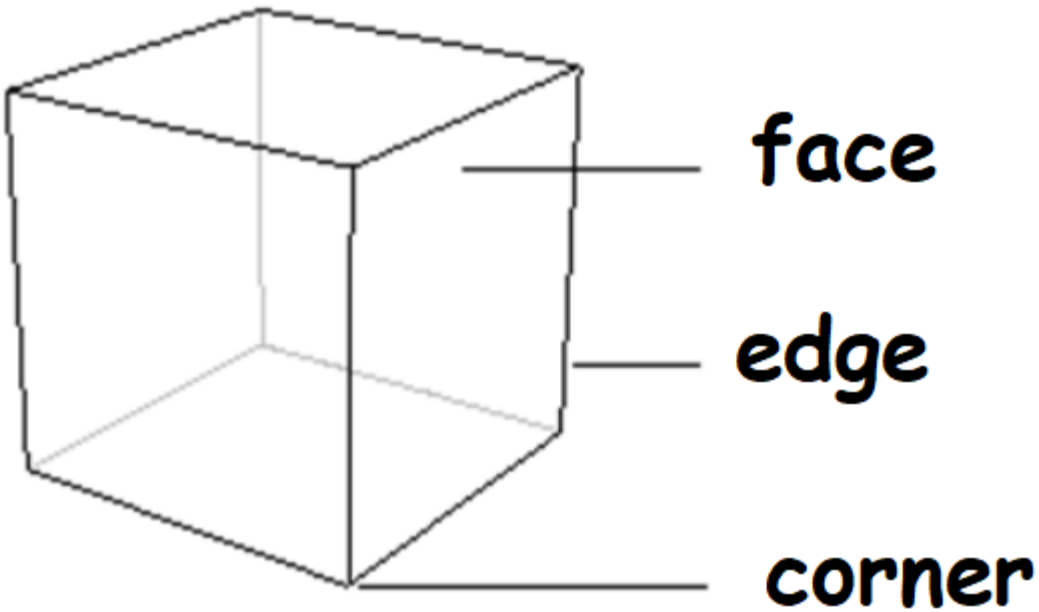
face
edge
corner

3D Shapes Around You

Name	We see...	What it looks like...
cube 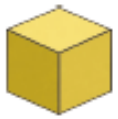	• 6 flat surfaces • 12 edges • 8 vertices • all edges are the same	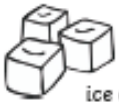 ice cubes 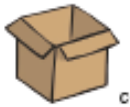 cardboard box blocks 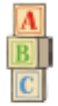
cuboid 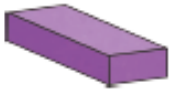	• 6 flat surfaces • 12 edges • 8 vertices • not all edges are the same	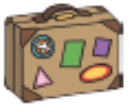 suitcase 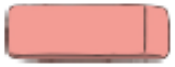 rubber book 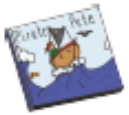
square-based pyramid 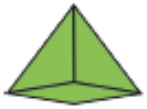	• 5 flat surfaces • 4 triangular faces • a sharp point • a square base	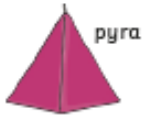 pyramid candle 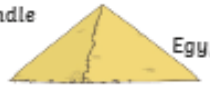 Egyptian pyramids
sphere 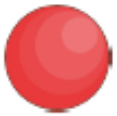	• perfectly round • no edges • no vertices	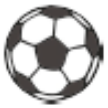 football 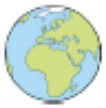 earth 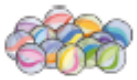 marbles
cylinder 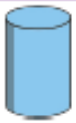	• 2 flat surfaces • 1 curved surface • 2 curved edges	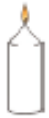 candle 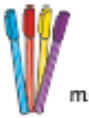 marker pen mug 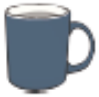
cone 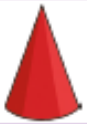	• 1 flat surfaces • 1 curved surface • a point	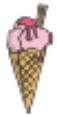 ice cream cone 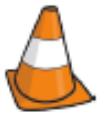 traffic cone party hat 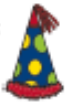

twinkl visit twinkl.com

What shape am I?

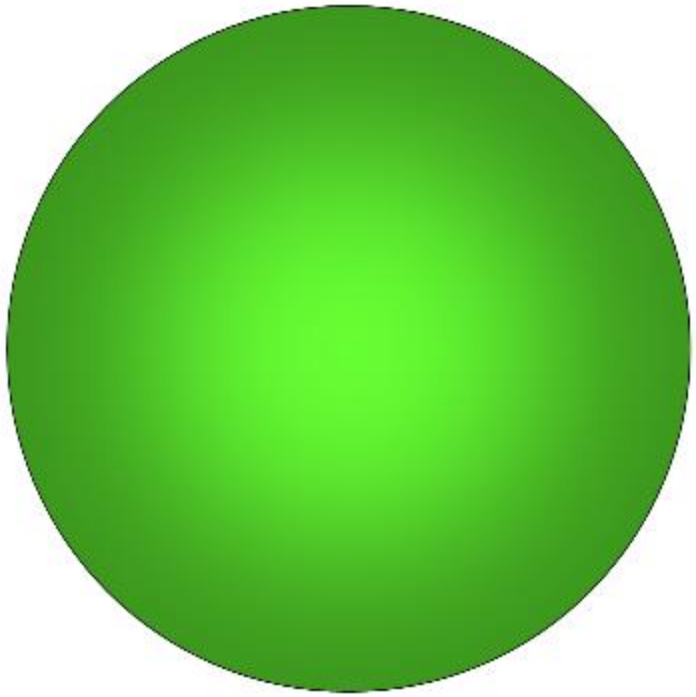

- I have no flat faces.
- I have no straight edges.
- I have just one curved face.

I am a .....?

I am a sphere.

What shape am I?

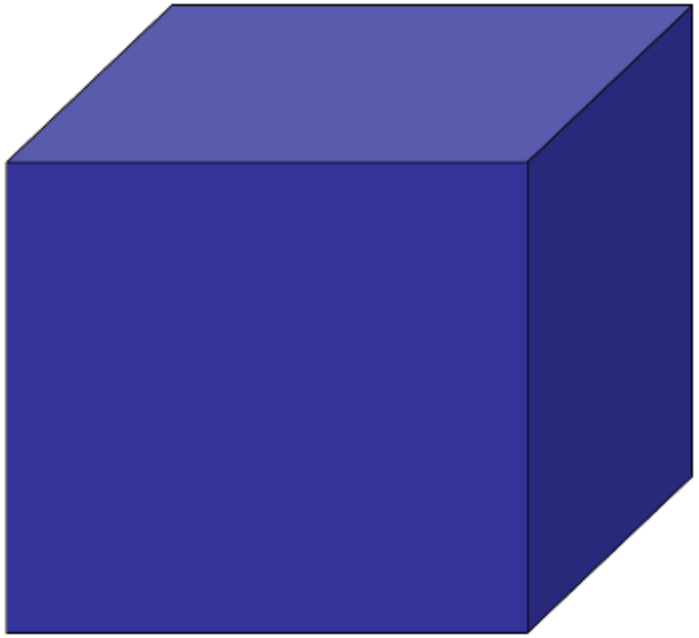

- I have 6 flat square faces.
- I have 12 straight edges.
- I have 8 corners.

I am a .....?

I am a cube.

What shape am I?

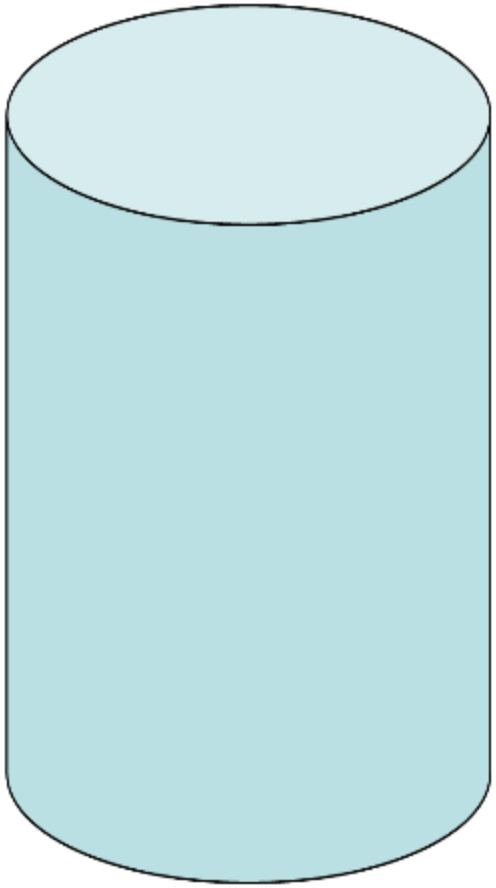

- I have 1 curved face.
- I have 2 flat circular faces.

I am a .....?

I am a cylinder.

3D shape hunt in your house.

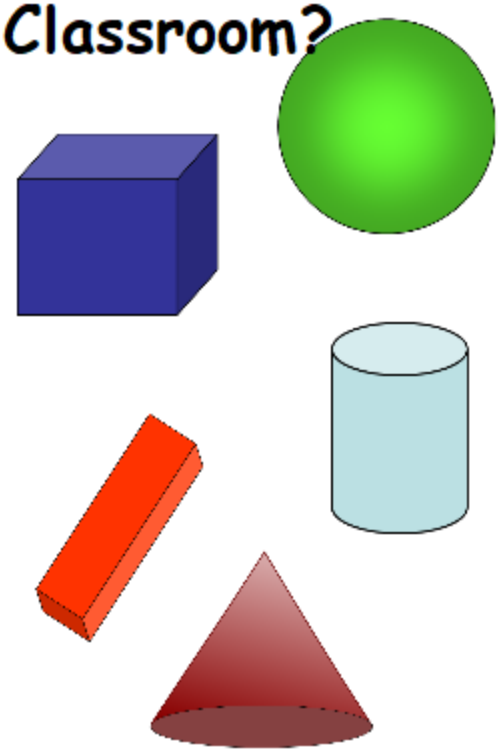

Can you find the following and draw or take a photo of the items for Google Classroom?

a cube- _____

a sphere- _____

a cuboid- _____

a cylinder- _____

a cone - _____